Section 4.5 – Graphs of Sine & Cosine Functions (Day 4)

<u>Homework for 4.5 day 4</u>

1. Write the equation that represents the following sinusoid graphs:

A)

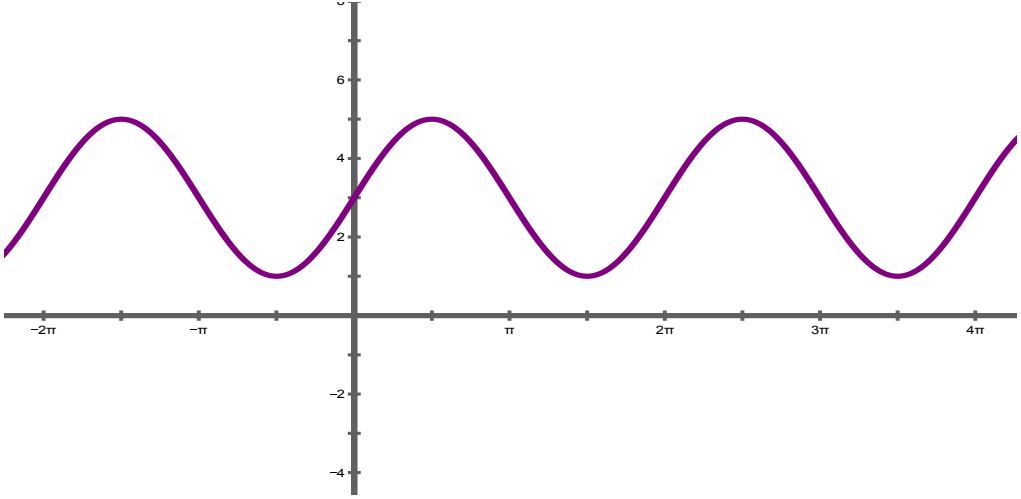

B)

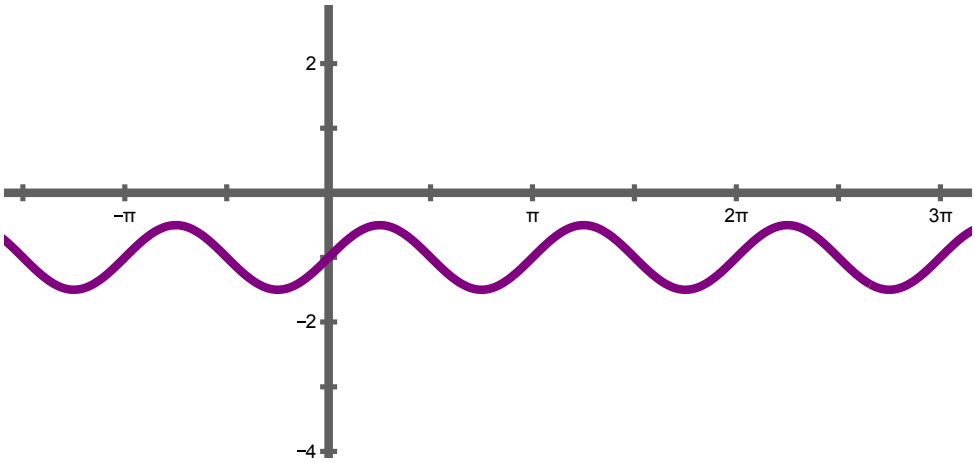

Section 4.5 – Graphs of Sine & Cosine Functions (Day 4)

C)

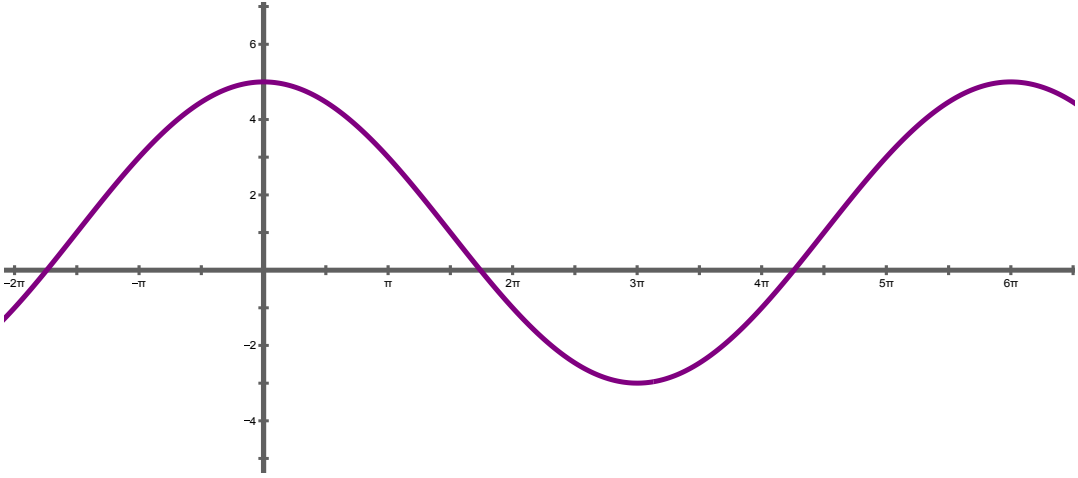

D)

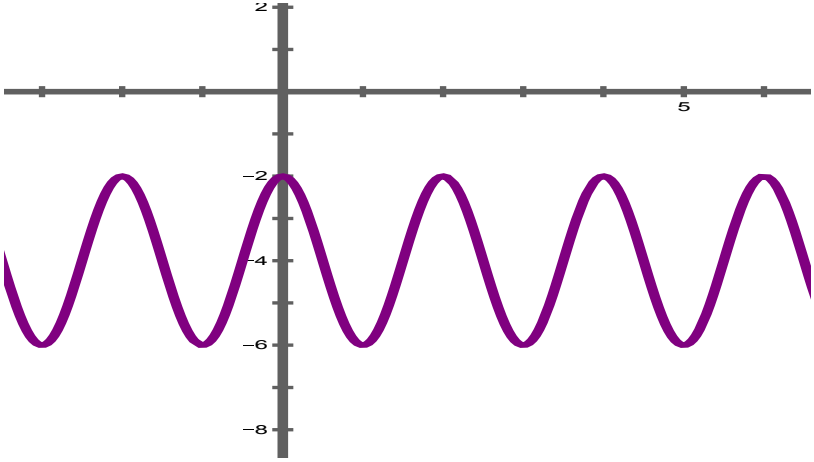

Section 4.5 – Graphs of Sine & Cosine Functions (Day 4)

2. Sketch the graph and write the sinusoidal model that represents the height of a rider above the ground y in terms of the time, t, if the rider gets on the ride at time 0 with a height of 0 feet, and then reaches the maximum height of 70 feet for the 1st time 80 seconds later

3. Write the equations for #63-70 from page 329 in your textbook (here is a scan of them)

63.

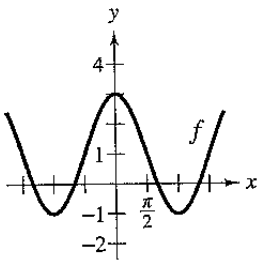

64.

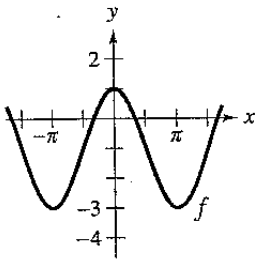

67.

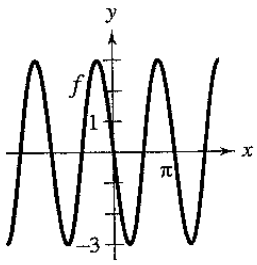

68.

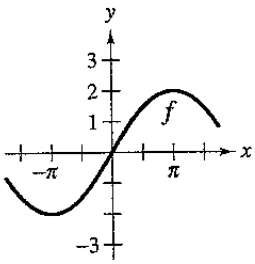

65.

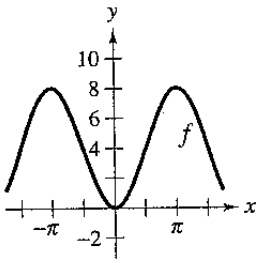

66.

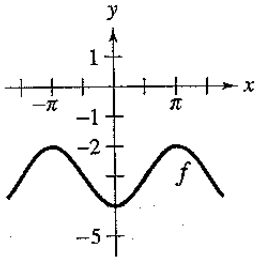

69.

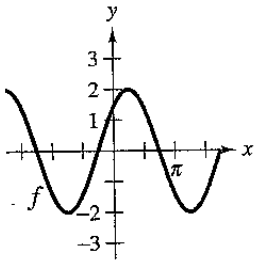

70.

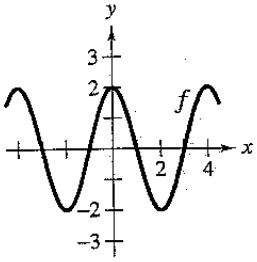